UNIVERSITY OF CAMBRIDGE INTERNATIONAL EXAMINATIONS
General Certificate of Education Advanced Subsidiary Level and Advanced Level

GEOGRAPHY **9696/32**

Paper 3 Advanced Human Options **October/November 2009**

INSERT

1 hour 30 minutes

READ THESE INSTRUCTIONS FIRST

This Insert contains all the Figures referred to in the questions.

This document consists of **5** printed pages and **3** blank pages.

IB09 11_9696_32_INSERT/2RP
© UCLES 2009

UNIVERSITY of CAMBRIDGE
International Examinations

[Turn over

https://xtremepape.rs/

Fig. 1 for Question 1

Changes in areas growing wheat and speciality crops* in the Prairies of Canada

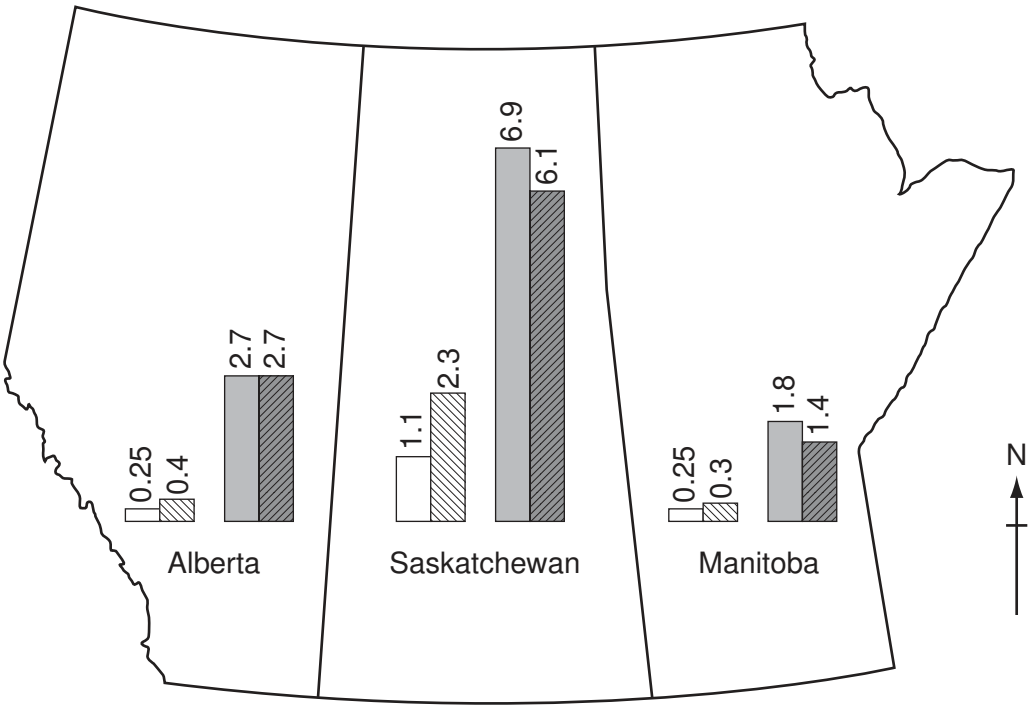

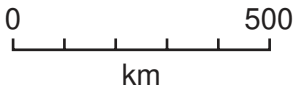

Key

1.8 million hectares

Alberta province (state)

	1993–5	2001–3
speciality crops		
wheat		

* Speciality crops include, in order of importance: field peas, lentils, mustard seed, canary seed, dry beans, sunflower seed, potatoes and other crops.

© UCLES 2009

https://xtremepape.rs/

Fig. 2 for Question 3

Energy consumption per person, 2007

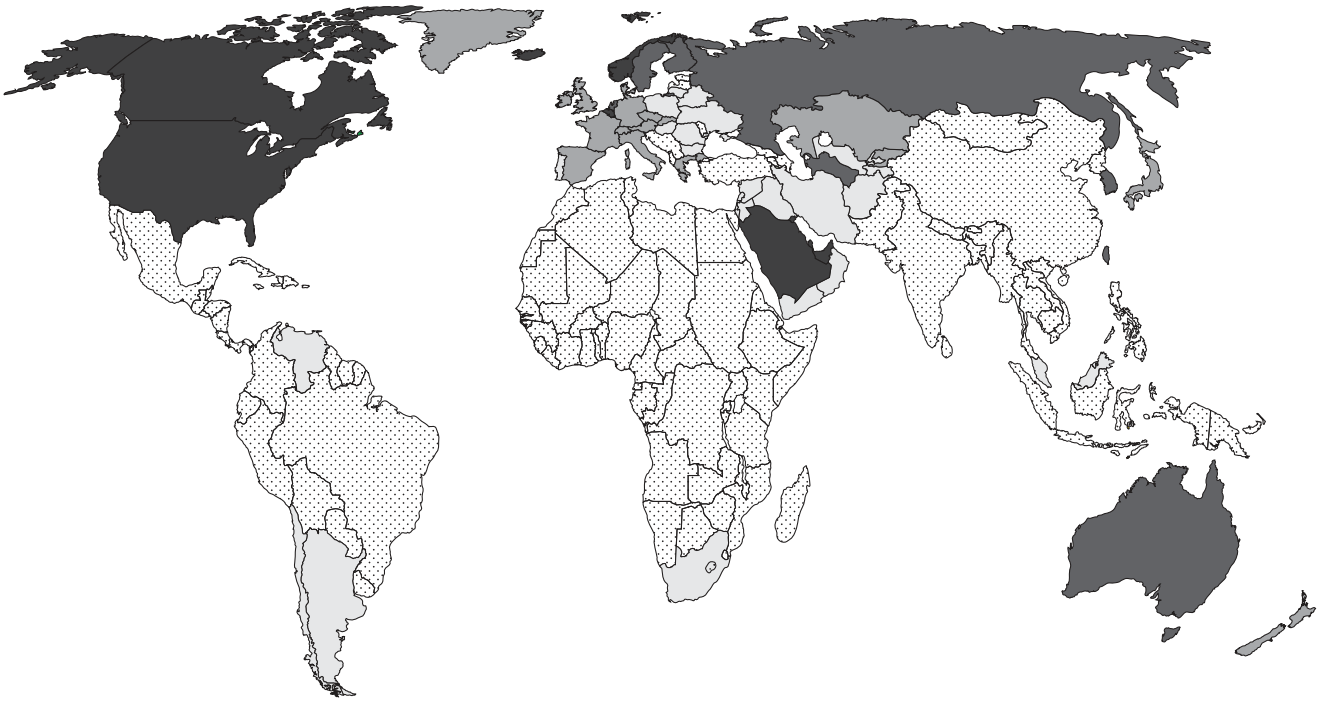

Key

toe (tonnes of oil equivalent) per person, of commercially traded fuels

- 0–1.4
- 1.5–2.9
- 3.0–4.4
- 4.5–5.9
- >6.0

https://xtremepape.rs/

Fig. 3 for Question 6

Changes in numbers of tourists visiting Australia, by country of residence, for the year ending June 2008, relative to the previous year

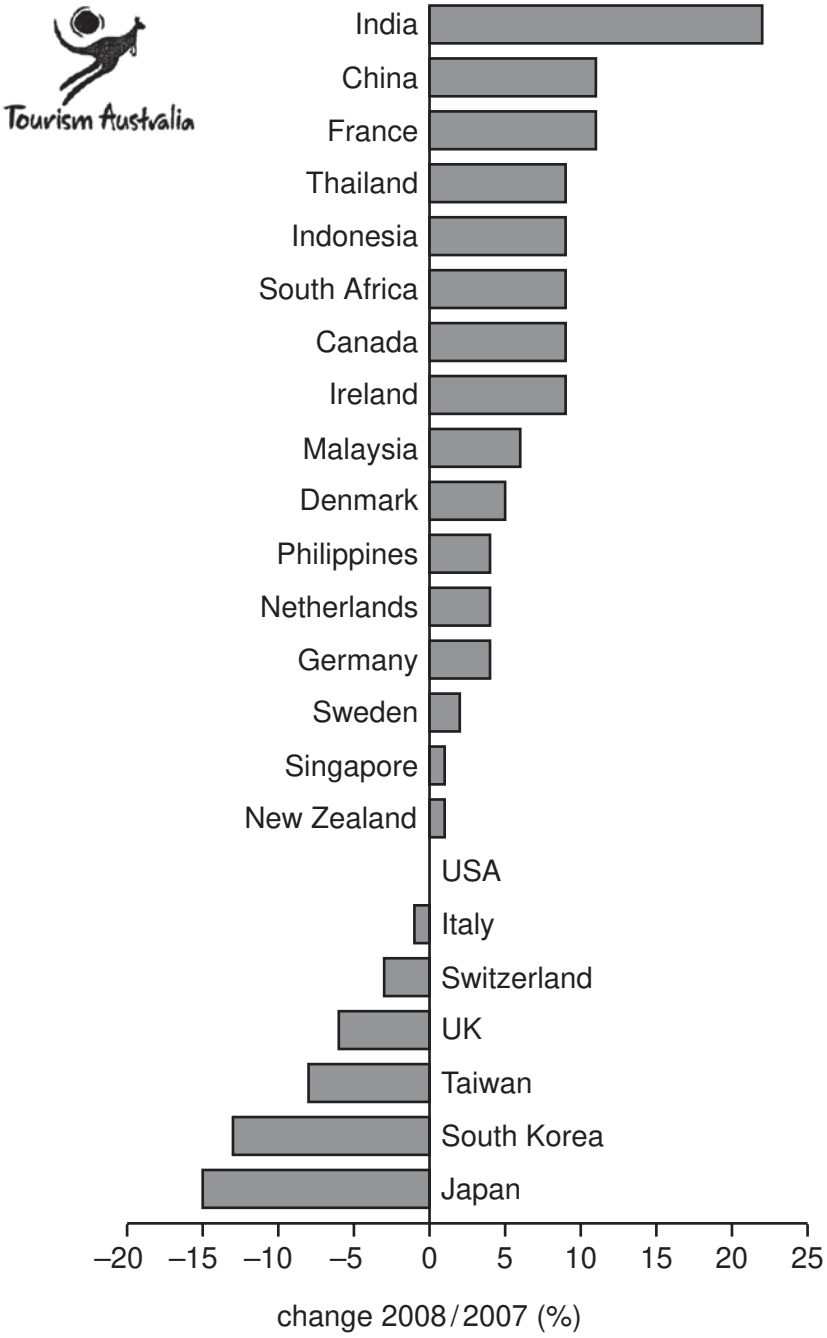

https://xtremepape.rs/

Fig. 4 for Question 8

China: life expectancy in 2000 and GDP per person in 2002, by province

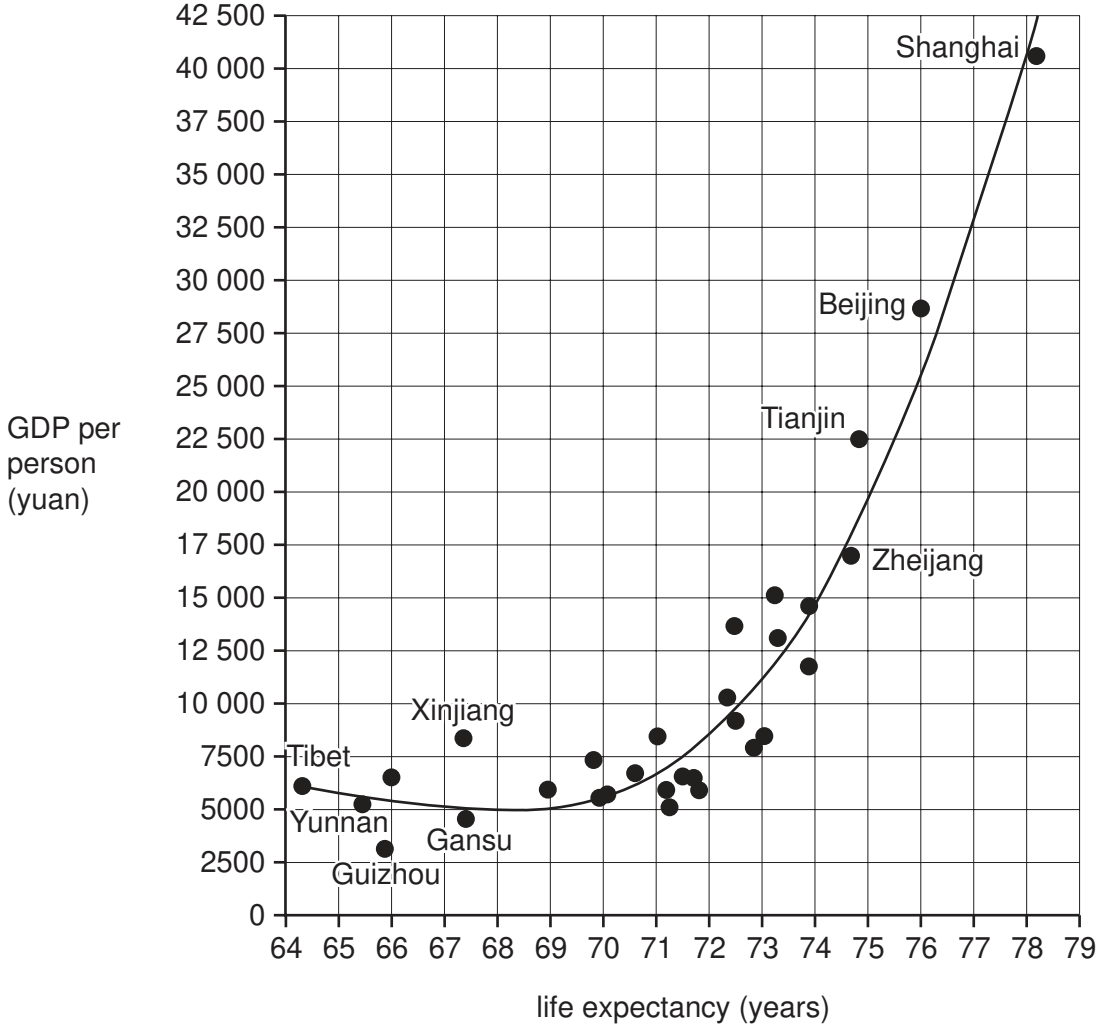

https://xtremepape.rs/

BLANK PAGE

https://xtremepape.rs/

BLANK PAGE

https://xtremepape.rs/

BLANK PAGE

Permission to reproduce items where third-party owned material protected by copyright is included has been sought and cleared where possible. Every reasonable effort has been made by the publisher (UCLES) to trace copyright holders, but if any items requiring clearance have unwittingly been included, the publisher will be pleased to make amends at the earliest possible opportunity.

University of Cambridge International Examinations is part of the Cambridge Assessment Group. Cambridge Assessment is the brand name of University of Cambridge Local Examinations Syndicate (UCLES), which is itself a department of the University of Cambridge.

https://xtremepape.rs/